المدرسة
الوطنية الأرثوذكسية
الشميساني

The National
Orthodox School
Shmaisani

Worksheet 4 | The Primary Stage of Grades (4-5)
2023-2024

Name: ..... **Subject:** **Math**
Date: / 11 / 2023 **Class:** Grade 4 CP (All Sections)

Objective: Be able to

Understand the meaning of a prime number.
Differentiate between prime and composite numbers.
Know square numbers up to 100

Prime number: is a whole number that has two factors ONLY One and the number itself.

Composite number: Is the whole number that has more than two factors. (Other than one and itself)

Square number: Is the product of multiplying the number by itself

1) Circle the square numbers from the box below.

1	49	4	17	36	89	144		
75	101	81	123	46	9			
100	25	66	16	121	12	64		

2) List the prime numbers between the given numbers below:

a) 0 , _____ , _____ , _____ , _____ , 10

b) 10 , _____ , _____ , _____ , _____ , 20

c) 20 , _____ , _____ , 30

3) Write true or false next t each of the following statements:

a) 12 is a multiple of 24_____

b) 15 is a factor of 3_____

c) 18 is a multiple of 9_____

d) 9 is a factor of 45_____

e) 42 is a multiple of 6 and 7_____

4) Factors of 24 are: _____

Composite factors: _____ Prime factors_____

5) Complete the table below:

Square Number Notation	Multiplication Expression	Answer
3^2		9
5^2	5×5	
	7×7	49
9^2		81
	10×10	

6) Write <, > or = to complete the statements:

20^2 ☐ 420

30^2 ☐ 900

3500 ☐ 50 squared

100 squared ☐ 1000

7) Complete the table below:

Array	Calculation	Square Number Notation
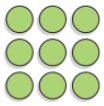	$3 \times 3 = 9$	$3^2 = 9$
		$4^2 =$
	$5 \times 5 =$	
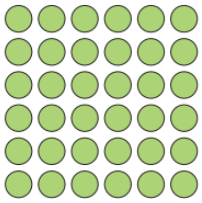	$6 \times 6 =$	
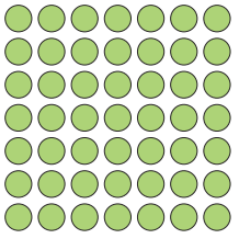		$7^2 =$