المدرسة
الوطنية الأرثوذكسية
الشميساني

The National
Orthodox School
Shmaisani

Worksheet 1| The Primary Stage of Grades (4-5)

2022-2023

Name: ..... **Subject:** Science

Food chains and food webs

Date: / / **Class:** Grade Four National (All Sections)

Objective/s - Classify consumers according to their diet.
Identify different parts of a food chain.

Question 1: Sort these animals into groups according to their diet (what they eat):

Lion	Elephant	Tiger	Rabbit	Cat	Bear
	Cow	Wolf	Deer	Monkey	Shark Human

Omnivores	Herbivores	Carnivores
Bear **Monkey** **Human**	**Elephant** **Rabbit** **Cow** **Deer**	**Lion** **Tiger** **Cat** **Wolf** **Shark**

Question 2: Match the following terms with the correct definition:

Predator	An organism that makes its own food
Prey	An animal that eats another animal
Producer	Shows the feeding relationship between different organisms
Food chain	An animal that is eaten by another animal

Question 3:

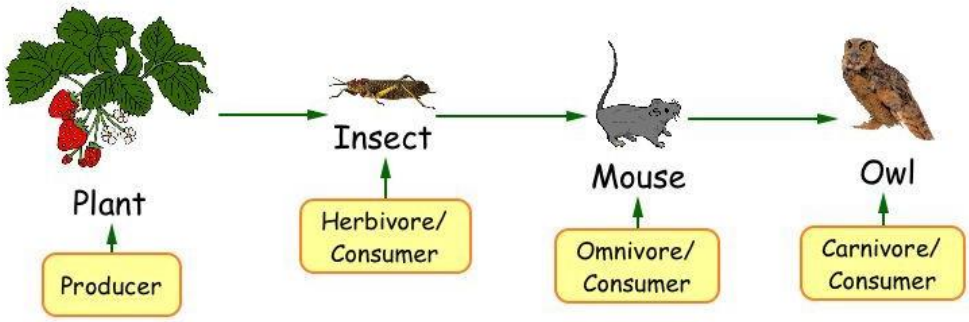

The diagram shows a simple food chain:

a) Name the producer in this food chain? **Plant**

b) From where does the producer get its energy? **The Sun**

c) What is the top predator in this food chain? **Owl**

d) Name the prey of the mouse in this food chain? **Insect**

e) Name the predator of the mouse in this food chain? **Owl**

f) How many consumers are there in this food chain? **3**

Question 4:

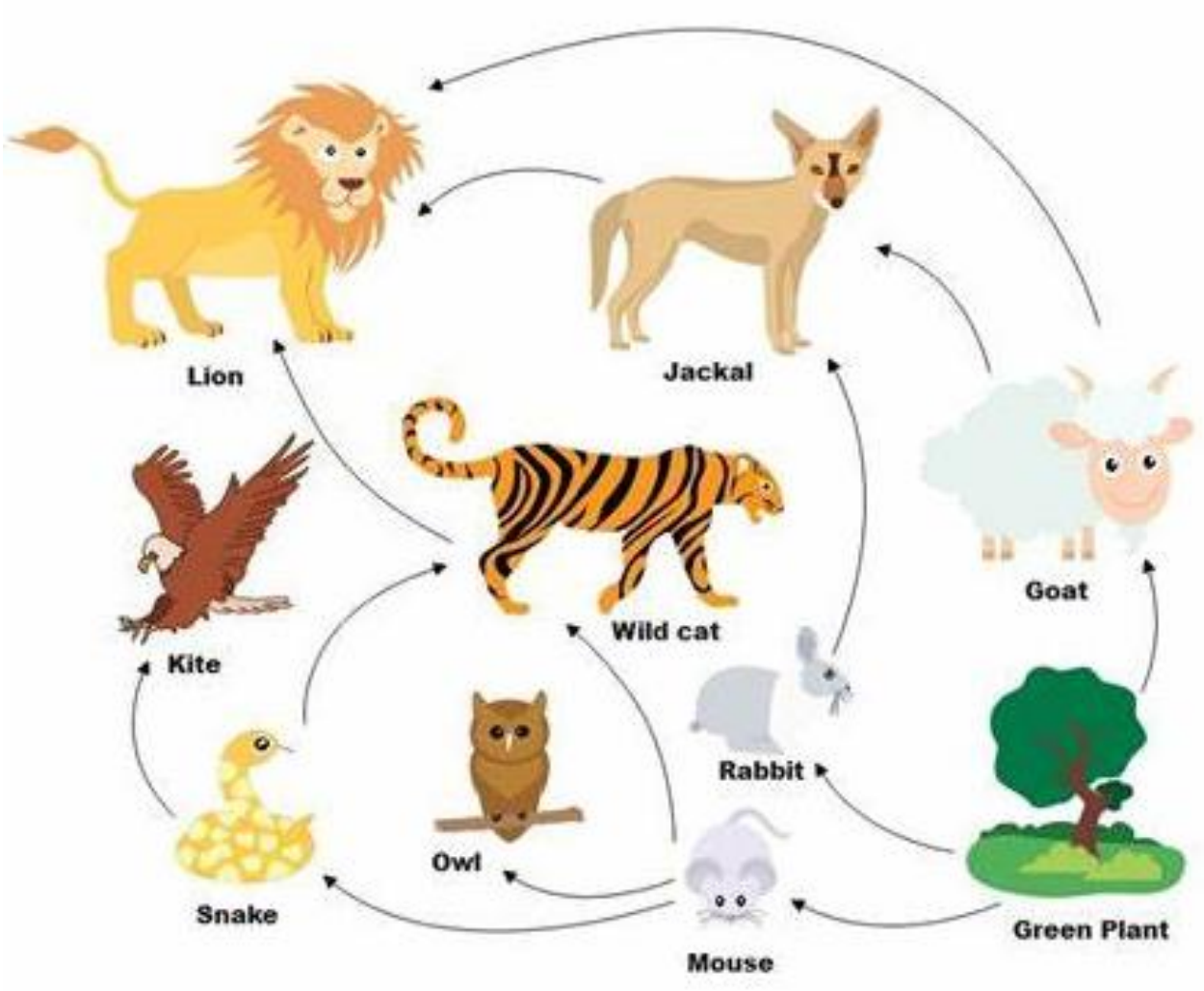

Look at this food web and answer the following questions.

A- Name the producer in this food web. **Green Plant**

B- How many consumers are there in this food web? **9**

C- What is the source of energy in this food web? **The sun**

D- Name the prey of the Wild cat. **Mouse/Snake**

E- Name the predator of the Mouse. **Owl/Snake/Wild cat**

F- Name one carnivore in this food web. **Lion**

G- Name one Herbivore in this food web. **Rabbit**

H- Name an organism that is a prey and a predator at the same time.

Snake/Wild cat/Jackal

I- Name the two top predators in this food web?

Lion/Kite

J- What do the arrows represent in the food chain?

The flow of energy.

K - Construct three food chains in this food web:

Green plant → Rabbit → Jackal → Lion

Green plant → Goat → Lion

Green plant → Mouse → Owl

Question 5:

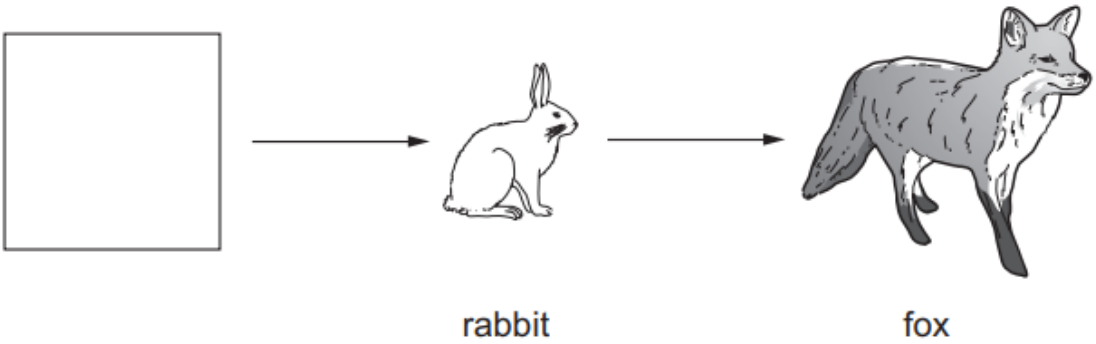

Look at the feeding relationship.

(a) Write down the name of this feeding relationship diagram.

Food Chain

(b) Which organism is missing from the box?

Grass (the producer)

(c) Tick (✓) the correct sentence.

Only the fox is a predator.	✓
Only the rabbit is a predator.	
The rabbit and the fox are both carnivores.	
The rabbit and the fox are both predators.	

Question 6:

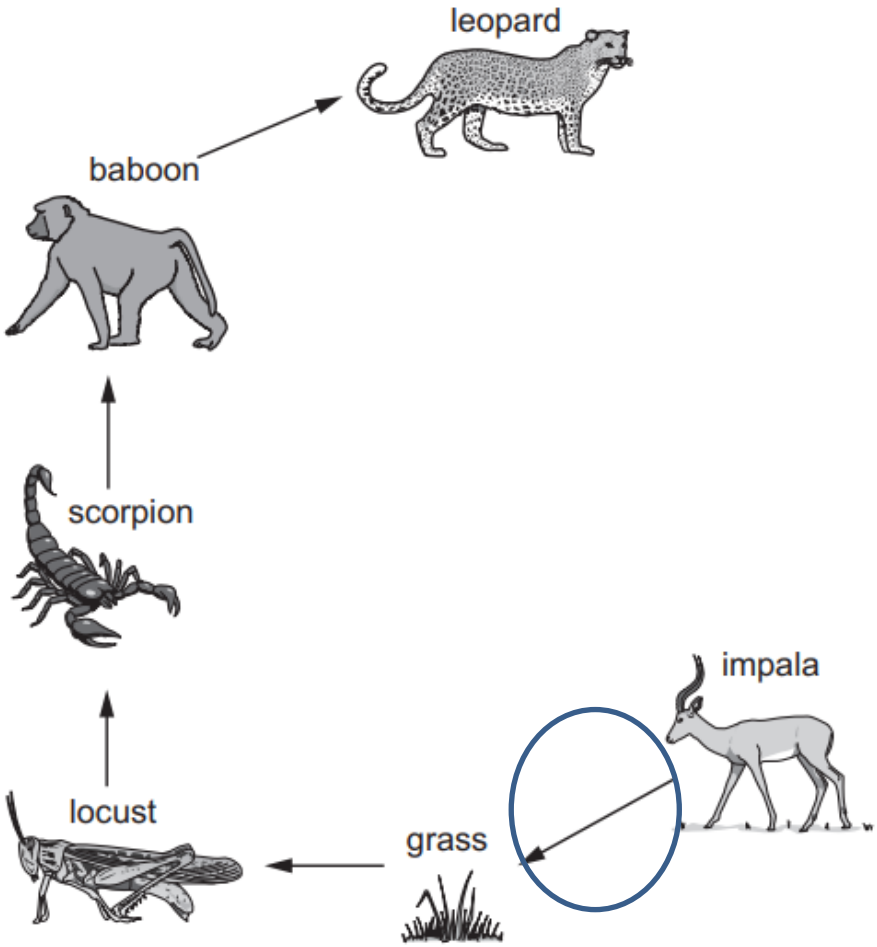

Carlos draws a food chain.

The food chain is **wrong**.

(a) Circle the part of the food chain that is wrong.

(b) The grass is a producer.

Explain why.

Because the grass makes its own food.

(c) The baboon is a predator.

Explain why.

Because it is a consumer that feeds on another consumer (Scorpion)