The Primary Stage of Grades 1-3

Math Worksheet # 6

Name: _____ Grade Two

Date: _____ Section: ____

Q1: Each number line below is different. Write the numbers that are marked by the arrows.

1)

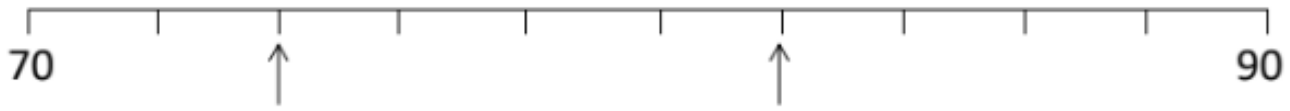

Counting by 2s

2)

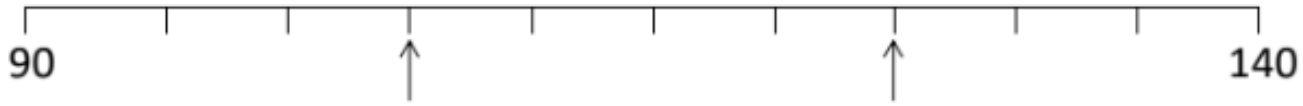

Counting by 5s

3)

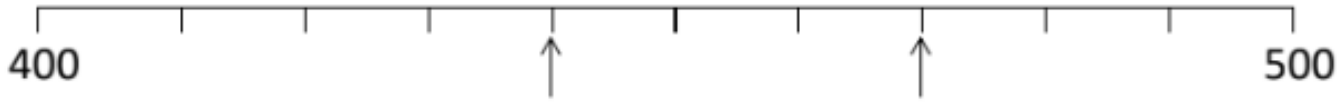

Count by 10s

4)

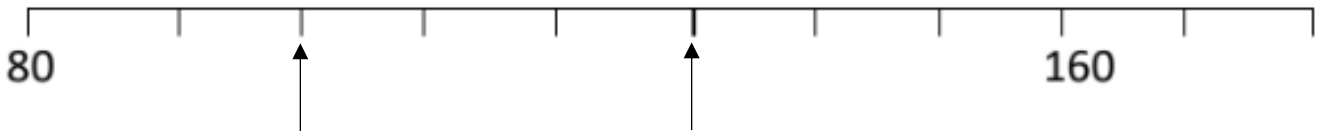

Count by 10s

5)

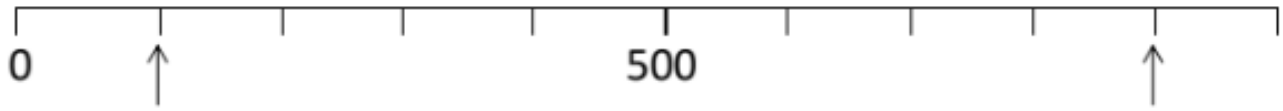

Count by 100s

Q2: Write down 3 numbers that lie between the following numbers

a. 0 100 ☐ ☐ ☐

b. 400 500 ☐ ☐ ☐

c. 650 750 ☐ ☐ ☐

Q3:

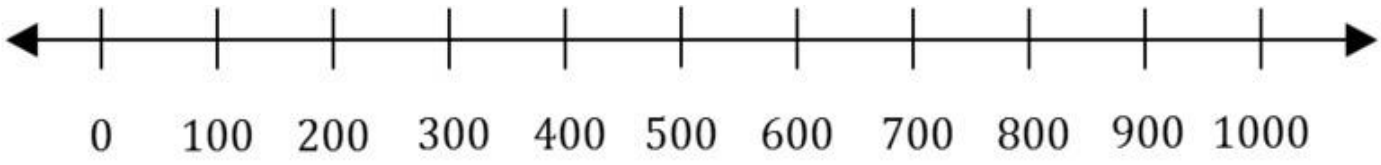

Draw an arrow with the letters (a, b, c, d or e) to show where you could place those numbers on the number line below.

a. 350 b. 950 c. 550 d. 150 e. 50