المدرسة
الوطنية الأرثوذكسية
الشميساني

The National
Orthodox School
Shmaisani

Worksheet |

Lower Secondary
Stage (6-8)

1st Semester | 2023-2024

Name: _____

Subject: Physics

Topic: Interpreting and drawing circuits

Objectives:

- To be able to interpret and draw circuits

Marks: _____/15

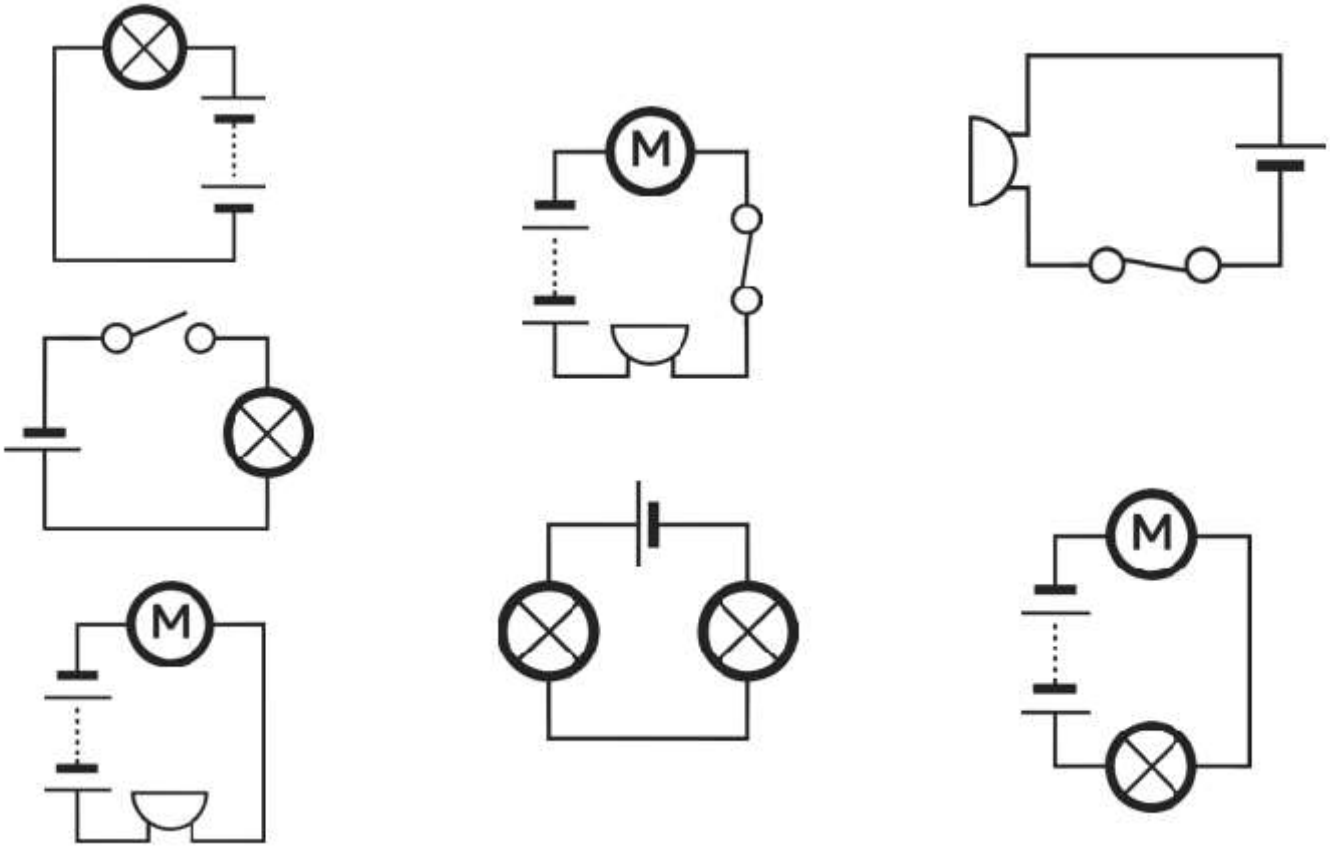

Look at the circuits below and label each part:

Draw the following circuits using the scientific circuit symbol:

	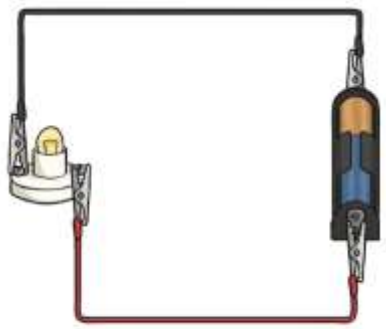
	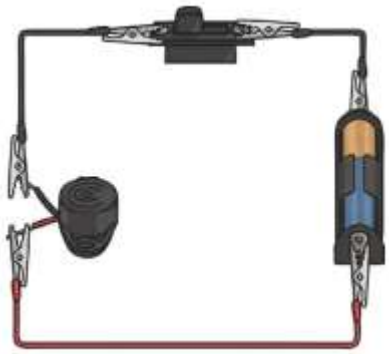

Draw the following circuits using the scientific circuit symbols:

A) Circuits should contain: a bulb, a cell, an ammeter

B) Circuit should contain: a three celled battery, two motors each working separately with a way to turn each one on/off in addition to ammeters and voltmeters