The Primary Stage of Grades 1-3

Math Worksheet # 4

Name: _____ Grade Two

Date: _____ Section: ____

Q1: You have four number cards. You can use each one once in each question.

2 5 7 6

a. What is the smallest 3-digit number you can make using those cards? _____

b. What is the largest 3-digit number you can make using those cards? _____

c. Make a 3-digit number with an even number of 10s. _____

d. Make a 3-digit odd number. _____

e. Make a 3-digit number in which the 5 is worth 50. _____

f. Make a 3-digit number in which the 2 is worth 200. _____

Q2: Arrange the given number cards to make a number that meets the given criteria

a. The digits are: 2 5 4

The number should be between 540 and 550

H	T	O

b. The digits are: 1 3 9

The number should be between 920 and 940

H	T	O

c. The digits are: 6 0 8

The number should be between 800 and 815

H	T	O

Q3: Write down the number you can make using these value cards.

a. 90 100 5 make ___ ___ ___

b. 4 90 700 make ___ ___ ___

c. 8 500 make ___ ___ ___

d. 20 300 make ___ ___ ___