المدرسة الوطنية الأرثوذكسية الشميساني

The National Orthodox School Shmaisani

The Primary Stage of Grades (4-5)
School Year 2022 - 2023

Name: _____

Date: / /

Unit (9): More about electrical circuits
Worksheet (1): Circuit symbols
Grade 5 CP (All sections)

Objective:

- Identify different circuit symbols.
- Draw circuit diagrams for circuits with different components.

Question 1: Complete the table by writing the correct component name in the box next to each circuit symbols.

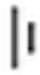	**Cell**
	Wire
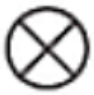	**Bulb**
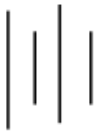	**A Battery (2 cells)**
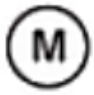	**Motor**
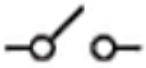	**An open switch**
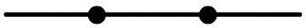	**A closed switch**

Question 2:

Draw a circuit diagram for each of the following electric circuits:

a.

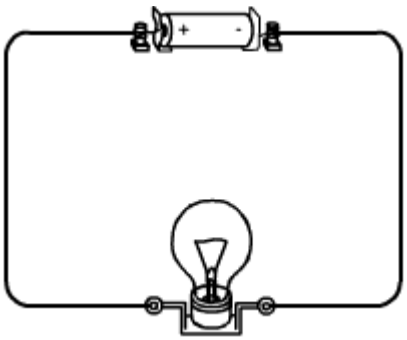

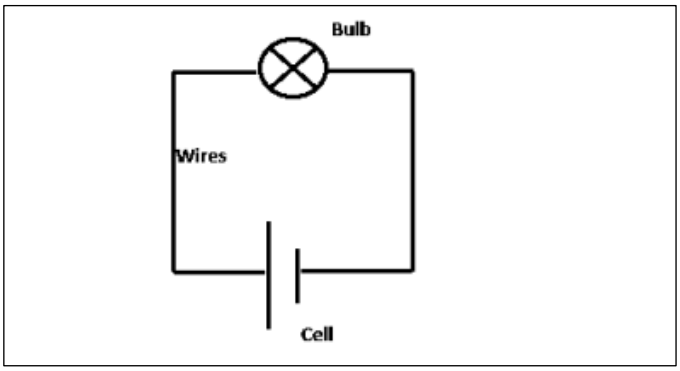

b.

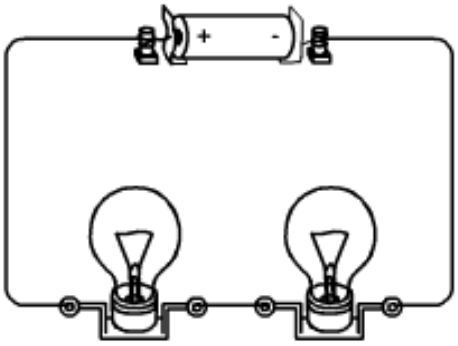

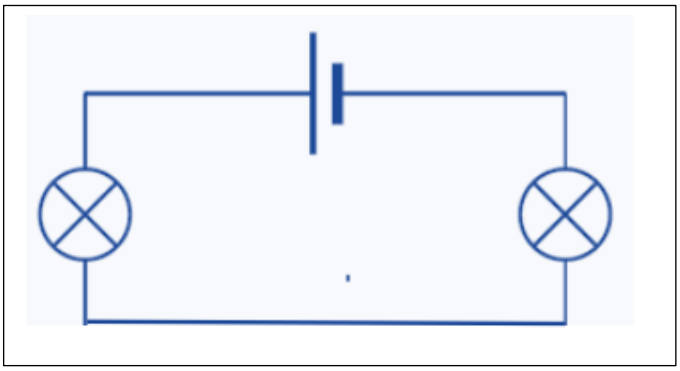

c.

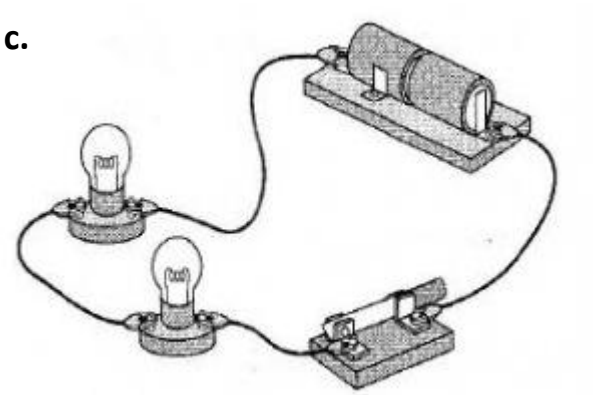

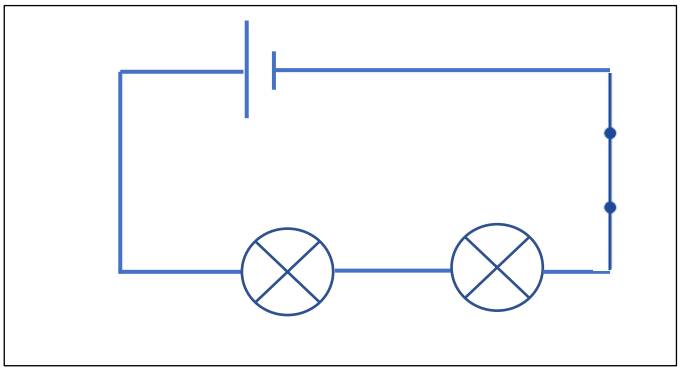