The National
Orthodox School
Shmaisani

Name: ___Key____ **Subject:** science

Worksheet (2): **The respiratory system**

Date: / / **Class:** **Grade: 6 national**

Objective:

- Identify the main organs of human respiratory system.
- Understand the function of each organ of the respiratory system.

Q1:

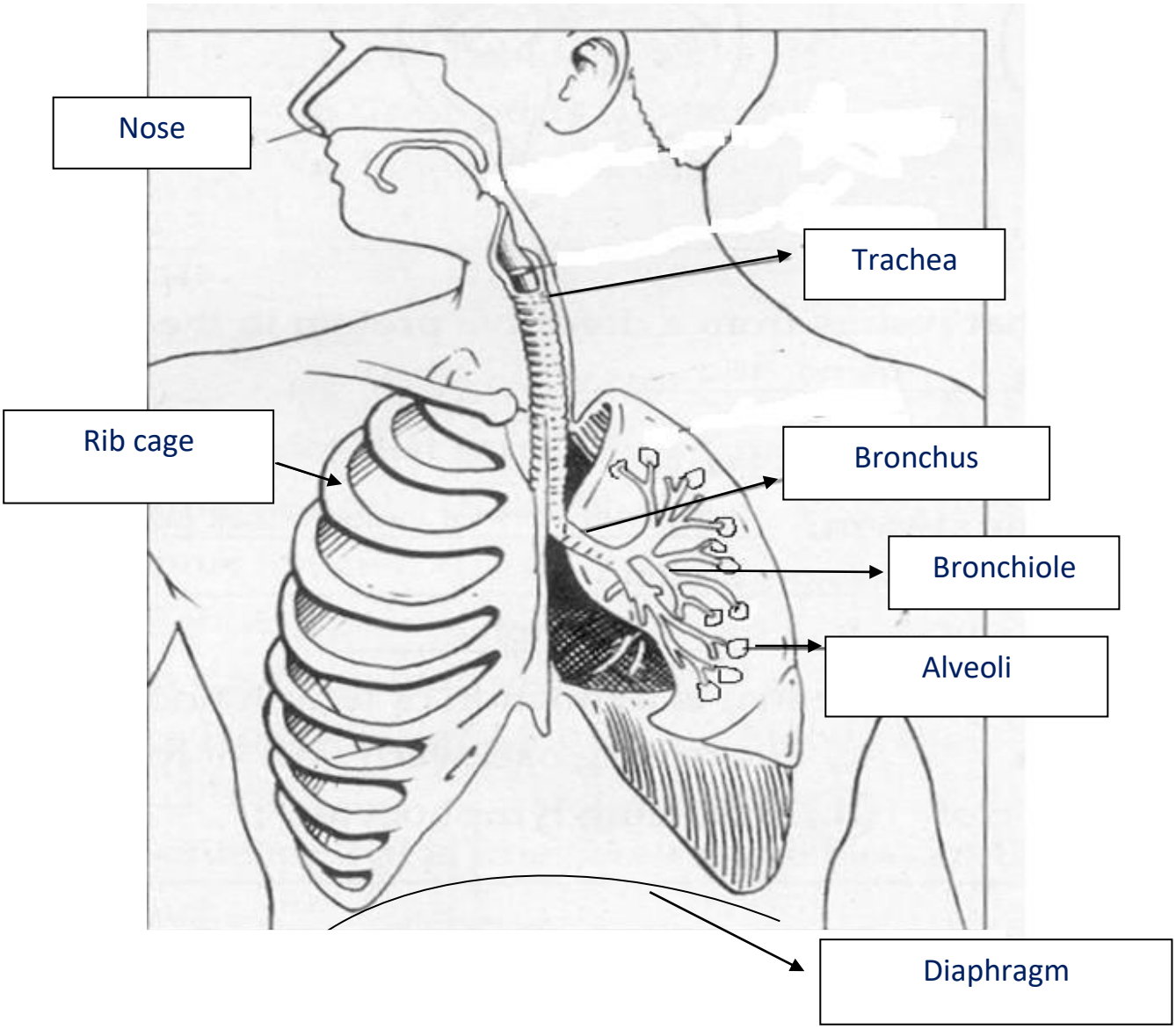

Lable the main organs in the respiratory system :

- **Q2:**

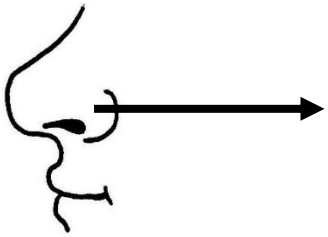

State the function of each part of your respiratory system below.

Part: …… Nose ……

Function: It warms and filters the air ……

……

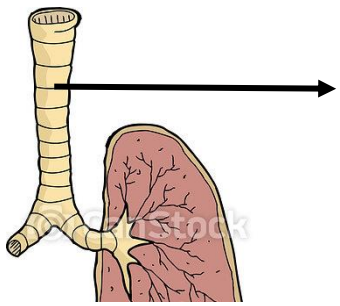

Part: …… Trachea……

Function: …. It is lined with fine hair and covered with mucus (مخاط) to filter the air……

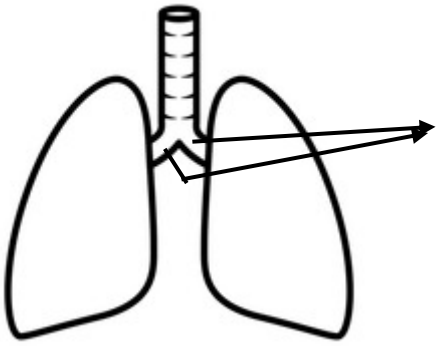

Part: … Bronchi ……

Function: … They deliver air into the lungs. ……

……

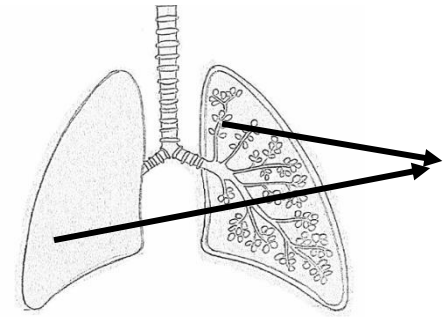

Part: …. Lungs …….

Function: … They are sponge -like organs which contain specialized cells for exchange gases.

…

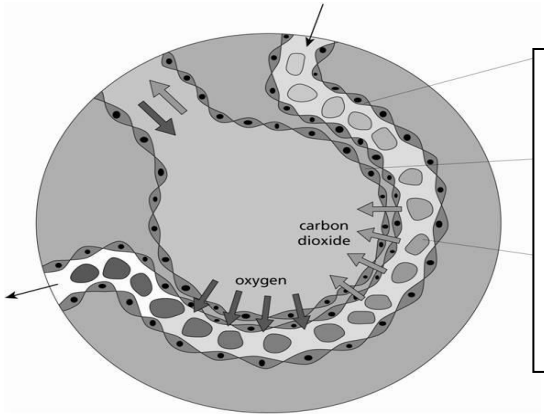

Part: ……Alveoli ……..

Function: … A specialized cell, where gas exchange takes place across its walls. It fives the blood oxygen and takes carbon dioxide from the blood to breath it out (exhale).

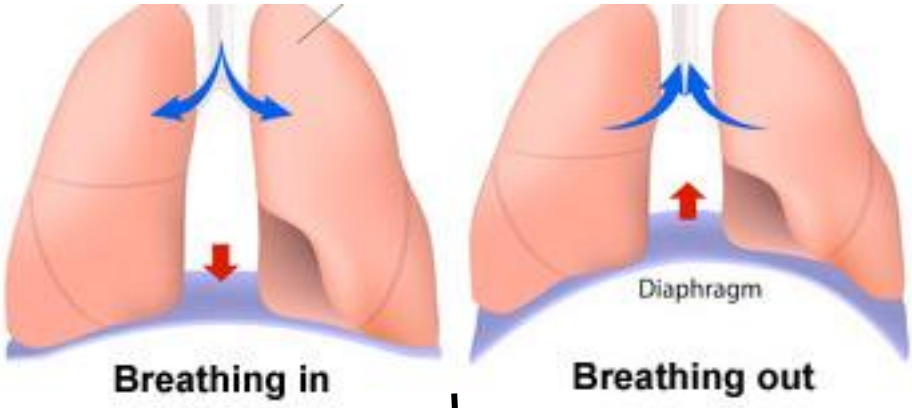

Part: … Diaphragm ……..

Function: It is a muscle that contracts and relaxes. As it **contracts** it becomes **flat** so the **lungs expand** to allow air to get in (inhaling).

Then it **relaxes** and **curves** to push **air out** (exhaling).

……..……

Q3:

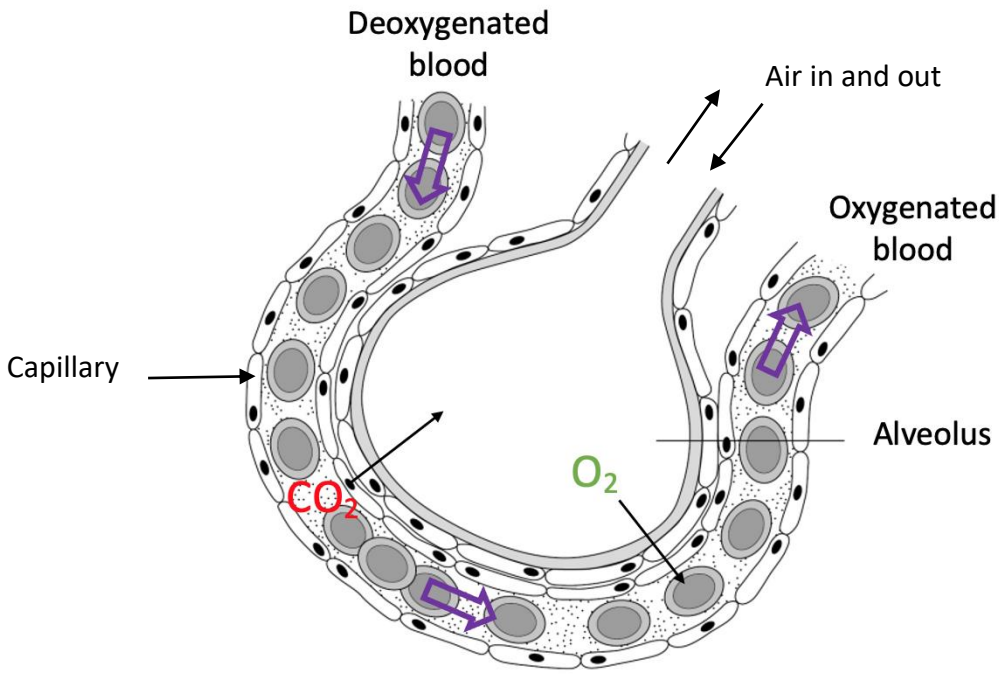

Describe the difference between breathing and respiration:

Breathing: Is the process of getting gases in and out of the body (inhaling and exhaling).

Respiration: A chemical process that takes place in each body cell to produce energy.

Respiration process =

Oxygen + Food → Energy + Carbon dioxide + Water vapor