المدرسة الوطنية الأرثوذكسية الشميساني

The National Orthodox School Shmaisani

The Primary Stage of Grades (4-5)
School Year 2022-2023

Name: _____

Subject: Science
Unit 6: Forces
Worksheet 1: Multiple Forces

Date: / /

Class: **Grade 4 CP(All sections)**

- **Objective/s:**
  Identify forces acting on different object, in different situations and directions.

Question One:

Label the following diagrams with the correct forces.

a.

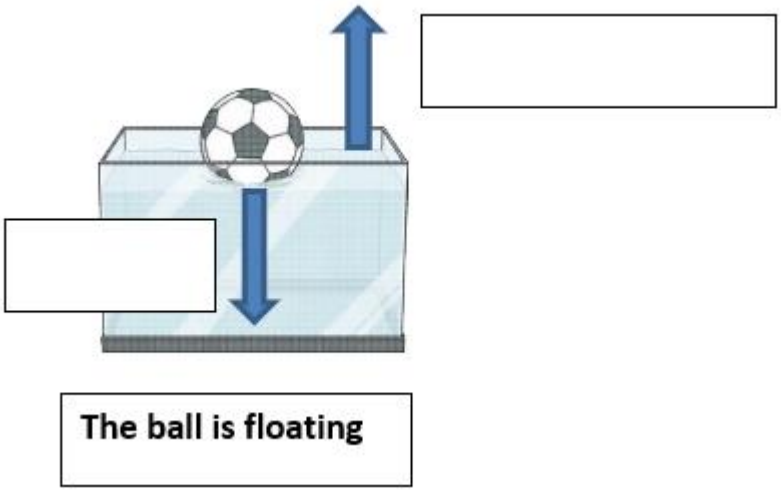

b.

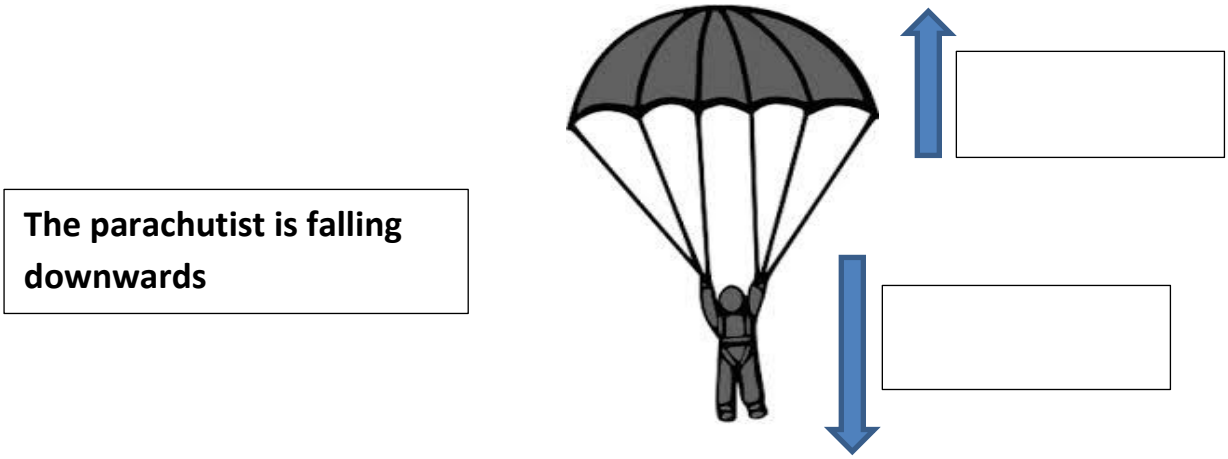

c.

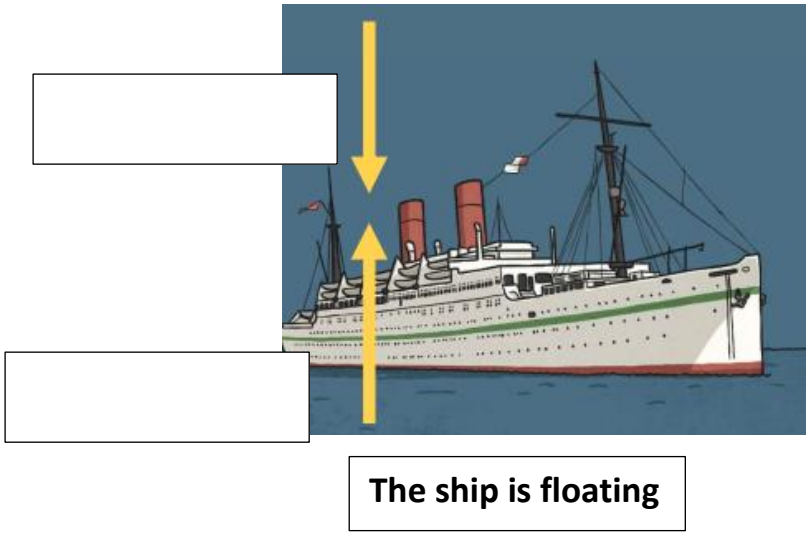

The ship is floating

d.

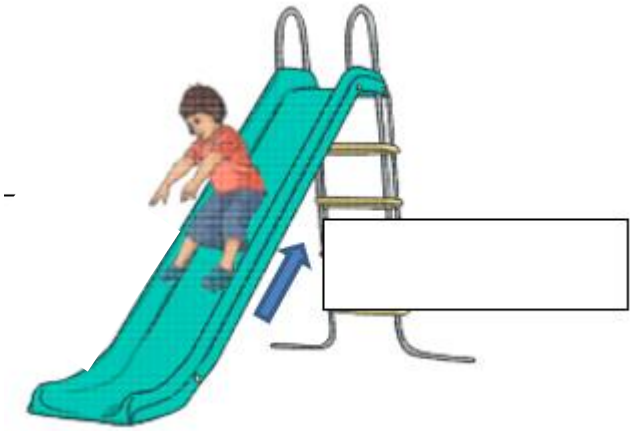

The boy is sliding down

e.

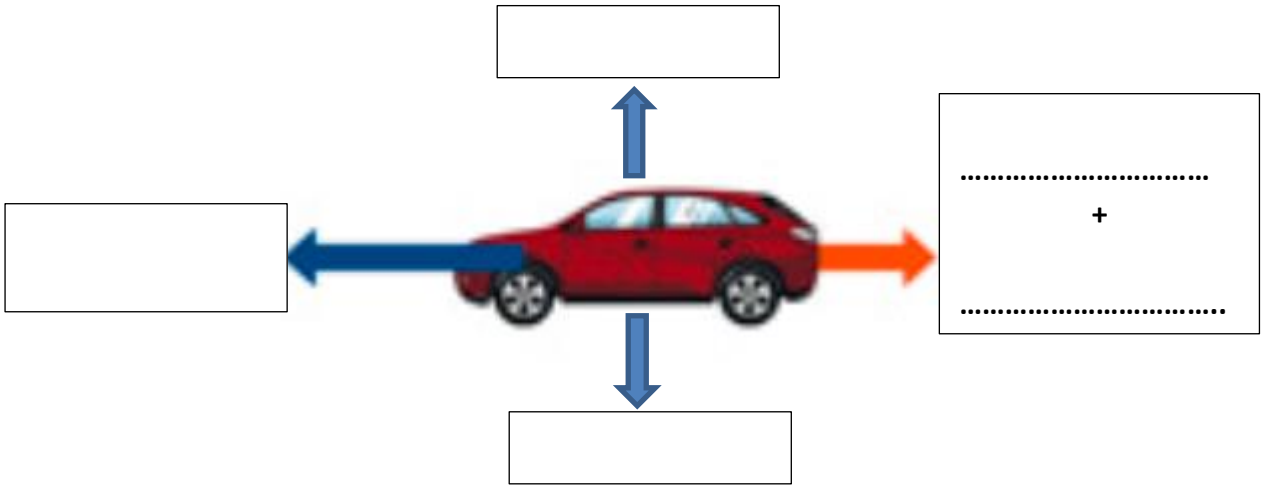

The car is moving in this direction

f.

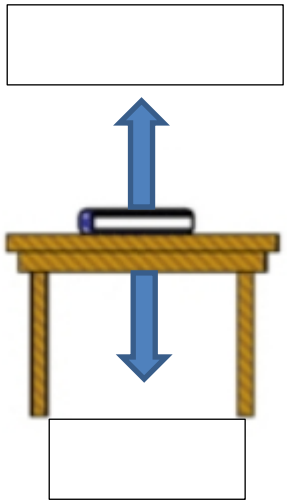

The book is on the table

g.

The boy is cycling forward

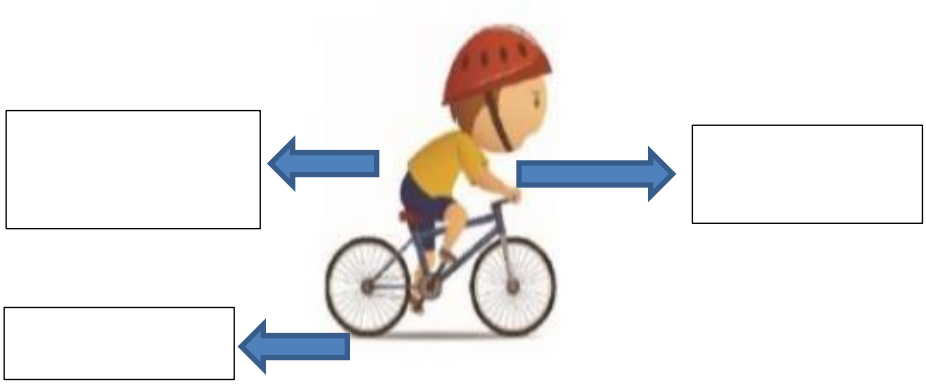

h.

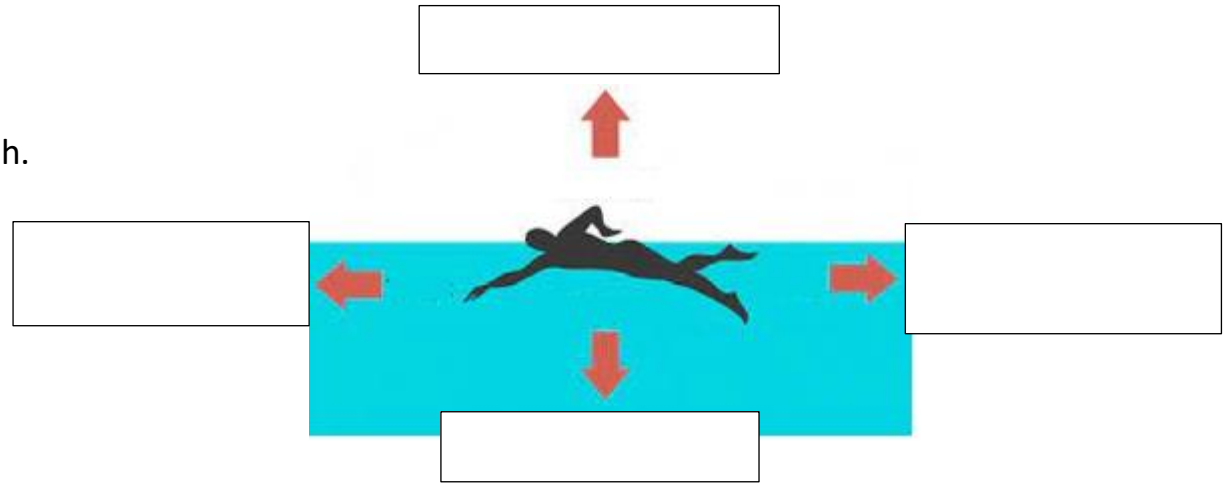

The man is swimming

Question 2:

The following force diagrams are wrongly labelled, label the forces correctly.

a.

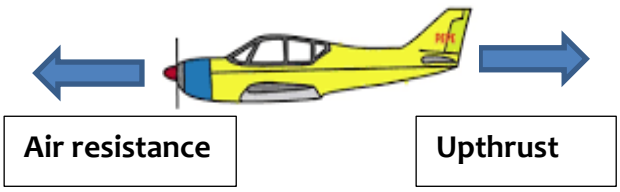

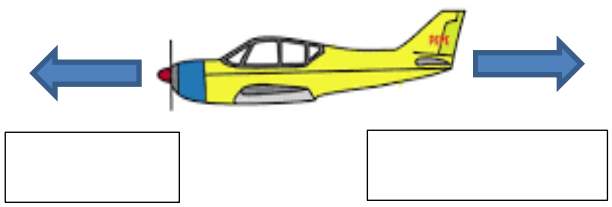

The plane is moving in this direction ⟵ :

Wrong:

Correct:

b.

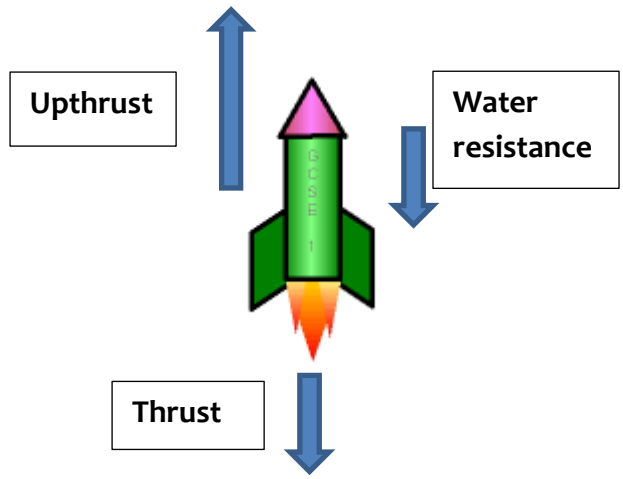

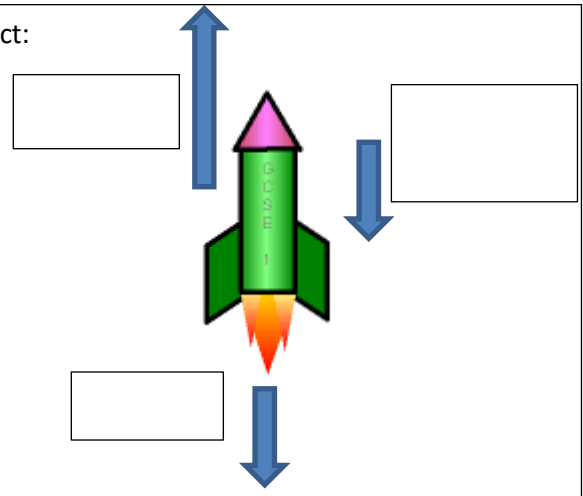

The rocket is launched upward:

Wrong:

Correct:

c.

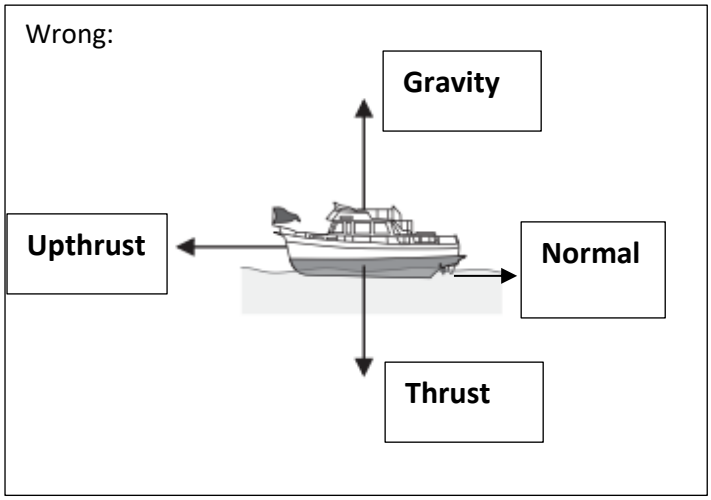

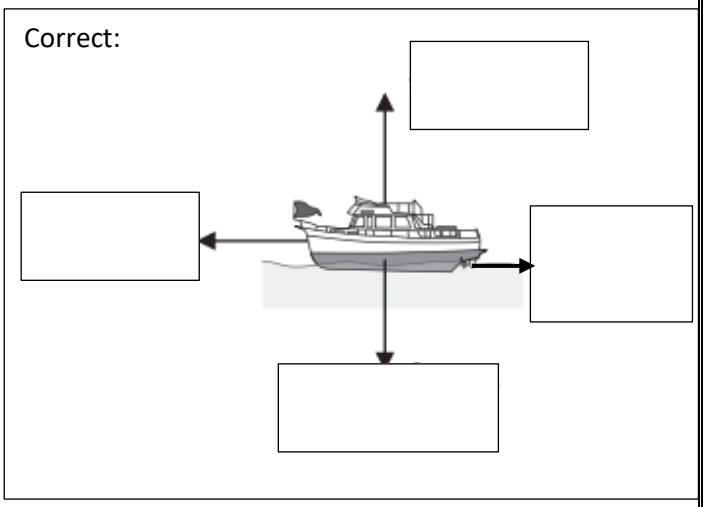

The ship is moving in this direction ⟵ :

Question 3:

a.

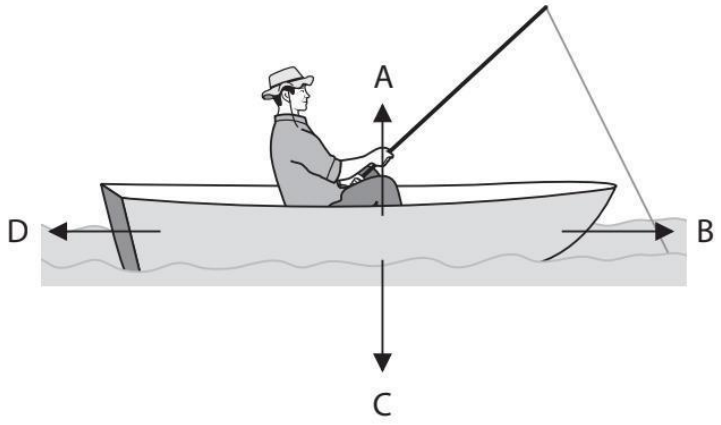

The diagram shows forces acting on a boat.

Which arrow represents the direction of upthrust?

☐ **A** ☐ **B** ☐ **C** ☐ **D**

b.

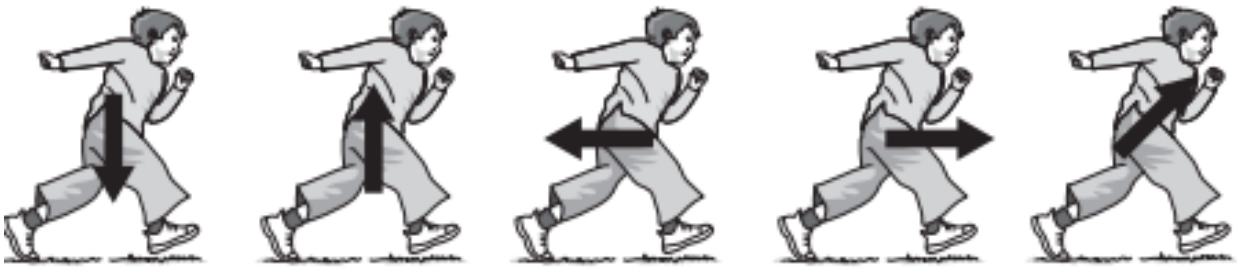

Pierre has five pictures showing him running.

A **B** **C** **D** **E**

He draws arrows on the pictures.

(a) Which picture shows the direction of the force of gravity?

Circle the correct answer.

A **B** **C** **D** **E** [1

(b) Air resistance slows him down.

Which picture shows the direction of air resistance?

Circle the correct answer.

A **B** **C** **D** **E** [1

Question 4:

John wanted to investigate the time taken by different sized papers when he drops them. He brought three pieces of paper with the same mass, he left one paper unfolded, folded the second one, and crumpled the third one. Then he dropped the three papers from the same height, and recorded the time taken by each paper to fall to the ground. He repeated his test again

Paper	**Time taken to fall to the ground (seconds) Trial 1**	**Time taken to fall to the ground (seconds) Trial 2**
A	6	5
B	2	2
C	4	3

1- Match the paper with the different size paper.

Paper		Size pf paper
Paper A		Crumpled ball of paper 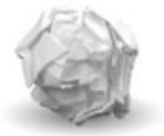
Paper B		Half-folded paper 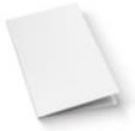
Paper C		Unfolded paper

1- Suggest a reason why Paper A took the longest time to fall. Explain your answer.

……
……
……

2- Identify the **control, the independent and the dependent variables** in this investigation.

Control: ……

Dependent: ……

Independent: ……

3- Why did he repeat his investigation more than one time?

……

4-

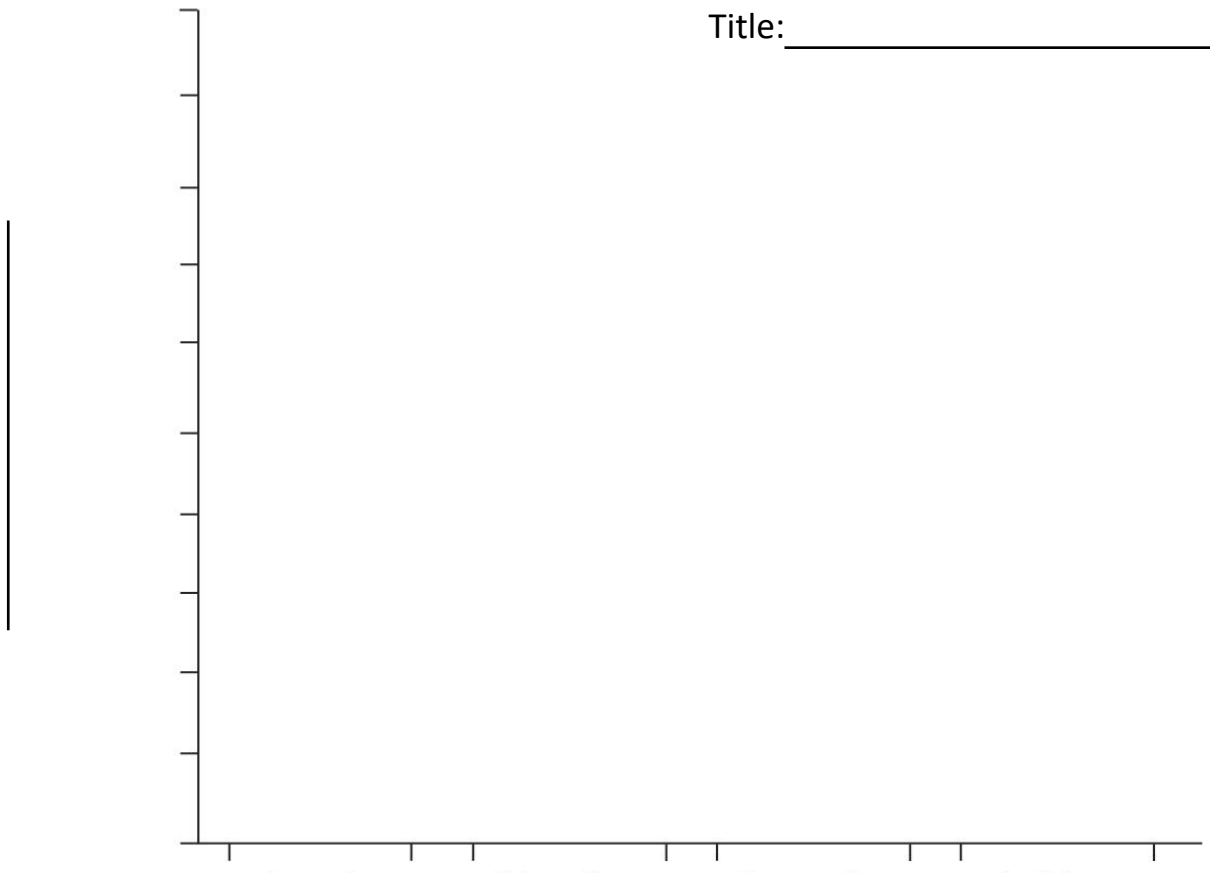

Draw a bar chart below to represent his results in trial 1.

Title:_____