المدرسة
الوطنية الأرثوذكسية
الشميساني

The National
Orthodox School
Shmaisani

The Primary Stage of Grades (4-5)
School Year 2022 - 2023

Name: _____ **Subject:** Science
Muscles and bones Worksheet (1)

Date: / / **Class:** **Grade Four National (All Sections)**

Question 1:

Fill in the table below with the types of muscles.

	Muscle Type:	**Where are they found?**	**Control:**
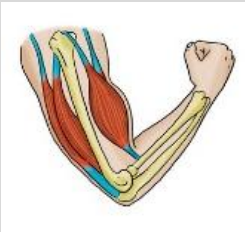			
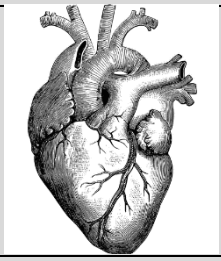			
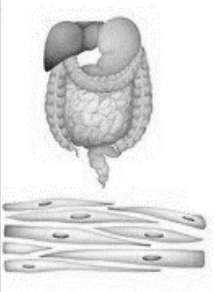			

Question 2:

a. State the functions of the skeleton:

1. …….

2. …….

3. …….. .

b.

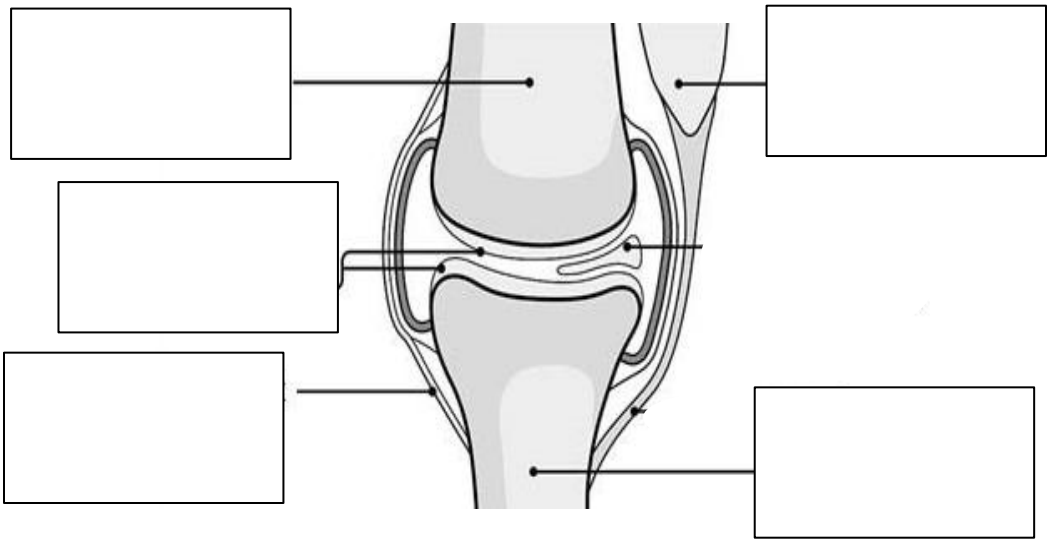

Label the following **joint** diagram:

Question 3:

a.

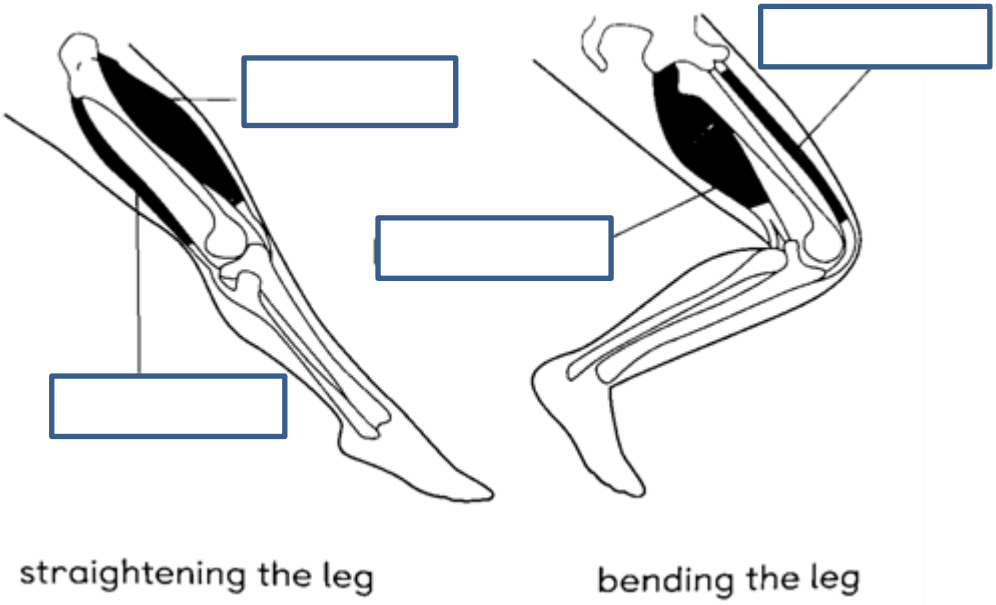

The diagram below shows the muscles in your leg when bending and straightening the leg. Write **contract** or **relax** next to each muscle:

b.

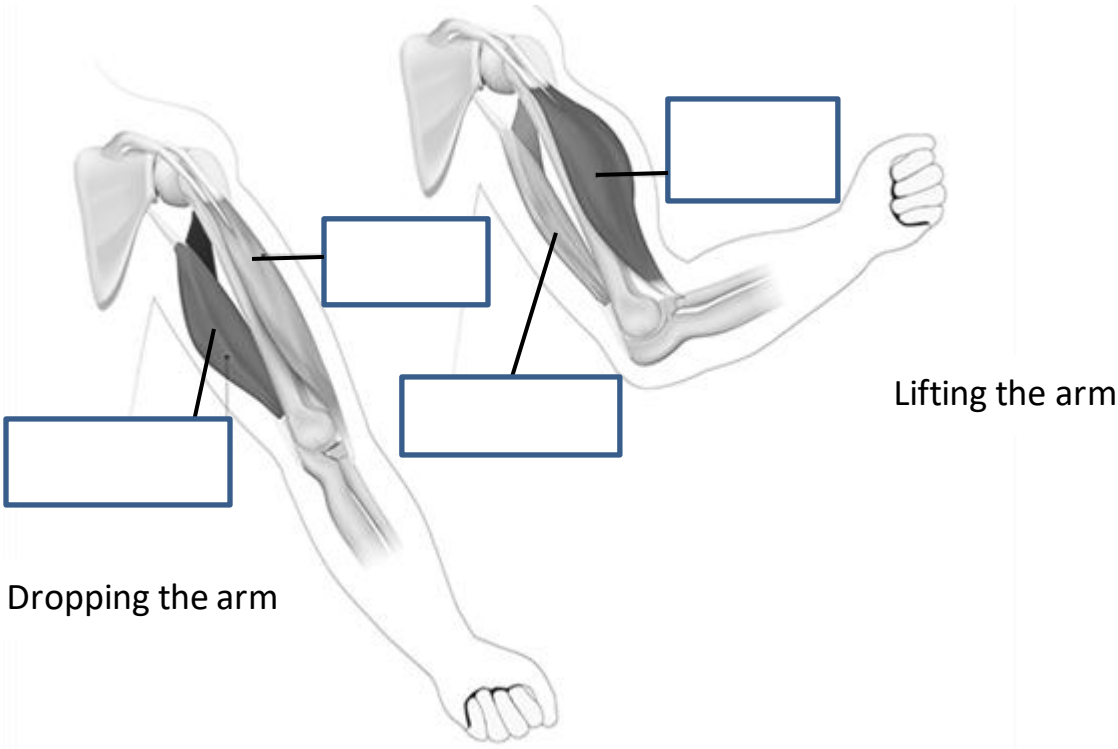

The diagram below shows the muscles in your arm when lifting and dropping the arm. Write **contract** or **relax** next to each muscle:

Question 4:

a. How many bones are there in human skeleton? ……

b. The strongest and longest bone in our body is the

……. Because it supports all the body's weight.

c.

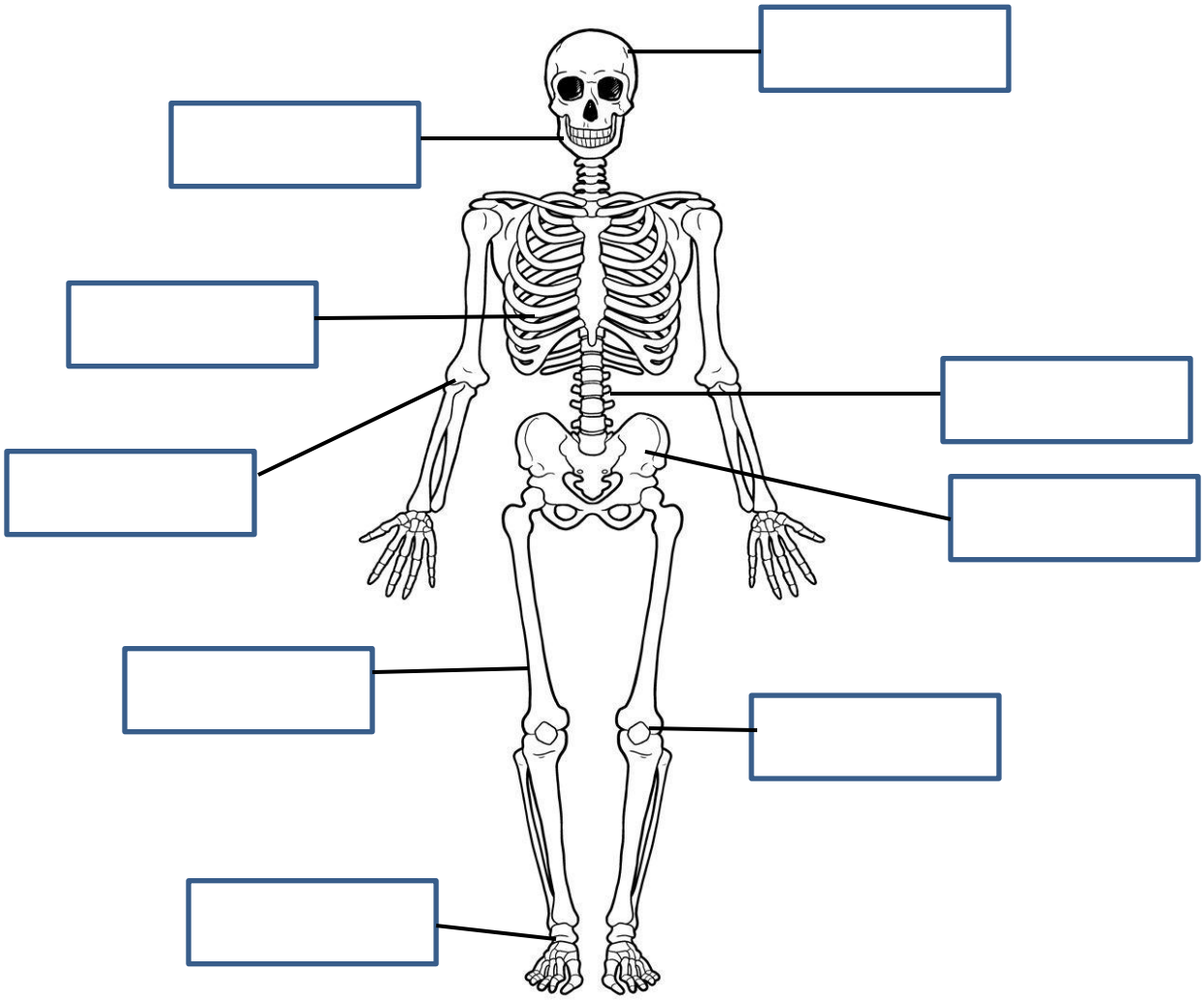

Use the words in the box to label the skeleton:

Rib cage	**Knee joint**	**Skull**	**Jaw**	**Spine**
Hip bone	**Thigh bone**	**Ankle**	**Elbow joint**	