Let's Review

1 Aminah is preparing to run a marathon. Which of these would provide her with the most energy for the race? Circle the correct answer.

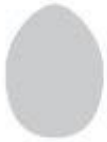

egg

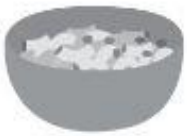

pasta

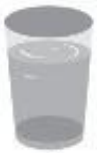

water

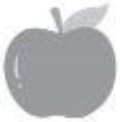

apple

2 Some people do not have a balanced diet. This can cause problems with their health.

Draw a line to match the diet to the problem it can cause.

diet	problem
too much fat	not much energy
too much sugar	heart disease
not enough protein	tooth decay
not enough carbohydrate	poor growth

3 Erin wants to eat cupcakes after every meal. Give **two** reasons why this could be unhealthy for Erin.

1- It is not an example of a balanced diet.

2- Too much sugar cause tooth decay and lead to diabetes.

4 Which organ connects the mouth to the stomach in the digestive system?
Tick (✓) the correct answer.

- anus ☐
- oesophagus ☑
- large intestine ☐
- small intestine ☐

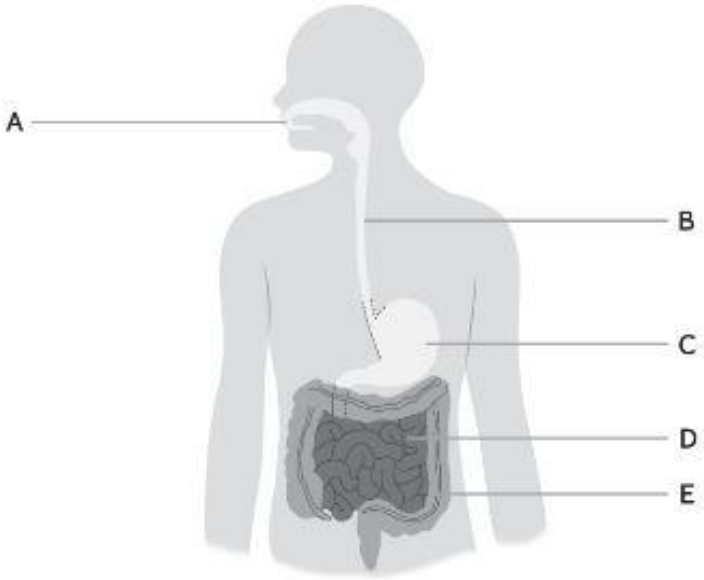

5 The diagram shows some parts of the human digestive system.

In which parts is food digested? Circle the **three** correct letters.

A B C D E

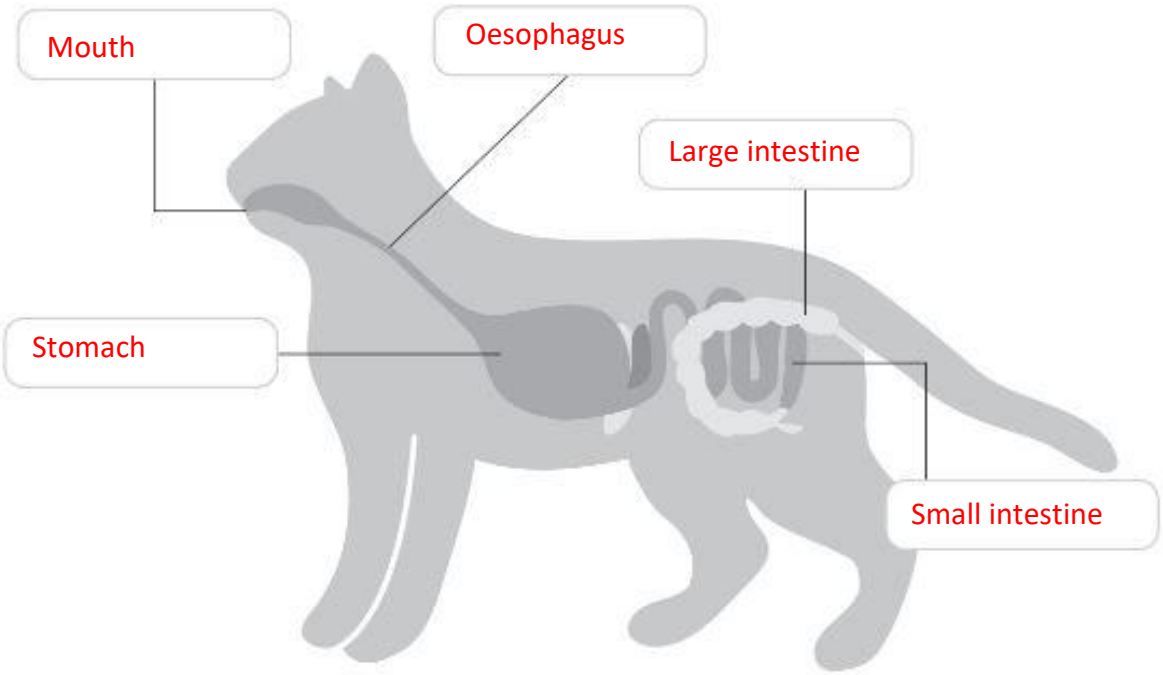

6 The diagram below shows the digestive system of a cat. Label the parts correctly.